Cambridge Assessment International Education

Cambridge IGCSE™

ECONOMICS **0455/12**

Paper 1 Multiple Choice **May/June 2021**

45 minutes

You must answer on the multiple choice answer sheet.

You will need: Multiple choice answer sheet
Soft clean eraser
Soft pencil (type B or HB is recommended)

INSTRUCTIONS

- There are **thirty** questions on this paper. Answer **all** questions.
- For each question there are four possible answers **A**, **B**, **C** and **D**. Choose the **one** you consider correct and record your choice in soft pencil on the multiple choice answer sheet.
- Follow the instructions on the multiple choice answer sheet.
- Write in soft pencil.
- Write your name, centre number and candidate number on the multiple choice answer sheet in the spaces provided unless this has been done for you.
- Do **not** use correction fluid.
- Do **not** write on any bar codes.
- You may use a calculator.

INFORMATION

- The total mark for this paper is 30.
- Each correct answer will score one mark.
- Any rough working should be done on this question paper.

This document has **12** pages. Any blank pages are indicated.

IB21 06_0455_12/3RP
© UCLES 2021

https://xtremepape.rs/

1 What is an advantage of competitive markets?

A Competition causes inequalities of wealth.

B Competition encourages the efficient use of resources.

C The economic problem of scarcity is eliminated.

D The right quantity of merit goods is guaranteed.

2 A multinational company (MNC) wishes to invest in a low-income country to expand its palm oil production.

What is **most** likely to make this investment possible?

A high cost of clearing forests to increase land for plantations

B increased demand for palm oil

C shortages of labour in the rural economy

D the removal of subsidies for palm oil production

3 A farmer sells land used for crops to a firm that will use the land for wind turbines to produce electric power.

What is the opportunity cost of this decision by the farmer?

A the cost of installing wind turbines

B the loss of revenue from crops that grow on the land

C the profit made from selling the land

D the reduced cost of producing renewable energy

4 What is **not** included in microeconomics?

A economies of scale

B forms of competition

C individual demand

D the inflation rate

© UCLES 2021

https://xtremepape.rs/

5 What determines a consumer's demand for a product?

	the consumer's income	the consumer's willingness to buy the product	the price of the product
A	✓	✓	✓
B	✓	✓	✗
C	✗	✓	✓
D	✓	✗	✓

6 Which problem will be reduced by a government subsidy to a firm?

A absence of a public good

B abuse of monopoly power

C overconsumption of a demerit good

D underconsumption of a merit good

7

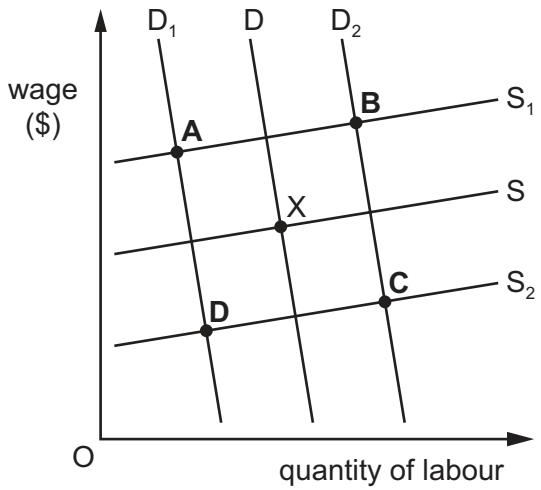

The diagram shows the market for information technology (IT) graduates. The original equilibrium was X. Later, more IT students graduated from university and greater use of artificial intelligence (AI) increased the demand for IT staff.

What is the new equilibrium?

8 In response to an increase in price from $5 per kilo to $6 per kilo, a farmer increased supply from 400 kilos to 500 kilos per week.

What is the price elasticity of supply?

A 0.8 **B** 0.9 **C** 1.2 **D** 1.25

https://xtremepape.rs/

9 What might cause consumers in a high-income economy to both save more and spend more?

A an increase in the rate of interest

B an increase in wealth

C expectation that prices will fall in the future

D inflation rising at a faster rate than wages

10 What would be a disadvantage of specialisation for a worker?

A a low price of the product that they make

B boredom due to repetition of the same task

C higher quality of the good

D the opportunity to undertake training

11

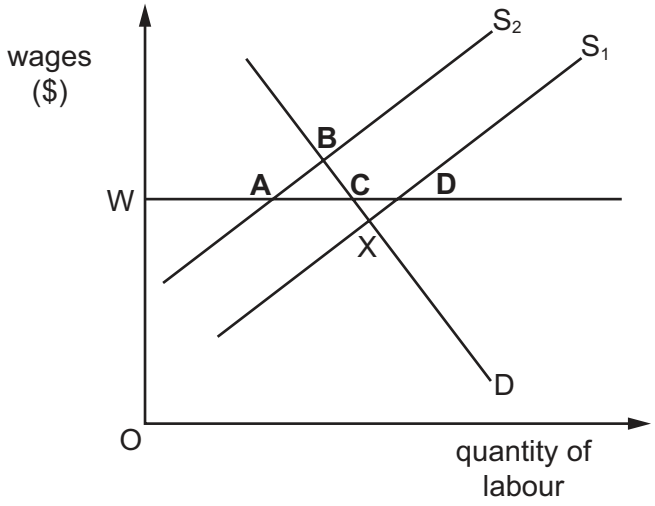

The diagram shows a market for labour. X is the original equilibrium. A trade union negotiates a minimum wage at W, and the government restricts the supply of immigrant labour.

What is the new equilibrium?

12 Which cost of production falls continuously as output increases?

A average fixed cost

B average total cost

C average variable cost

D total variable cost

https://xtremepape.rs/

13 A Swedish furniture maker bought a Romanian firm that owned 83 000 hectares of trees.

Which type of merger is this **most** likely to be?

A diversification

B horizontal

C vertical backward

D vertical forward

14 What is calculated when price is multiplied by the quantity demanded of a product?

A average revenue

B profit

C total cost

D total revenue

15 A private sector firm is the only supplier of rail services between two cities.

What will stop the firm charging very high ticket prices?

A barriers to entry into rail services

B competition from public road transport

C government policy encouraging monopoly power

D high costs of maintaining rail tracks

16 What is a fiscal policy measure?

A direct tax

B exchange rates

C interest rates

D regulation

17 A government uses expansionary monetary policy.

What does the government decrease?

A bank lending

B interest rates

C the budget deficit

D the money supply

https://xtremepape.rs/

18 A country is experiencing unemployment. It has a progressive income tax policy and benefits for the poor. The government aims to increase employment and reduce income inequality.

Which fiscal policy measures are **most** likely to achieve these aims?

	income tax	benefits for the poor
A	decrease the highest tax rate	decrease
B	increase the highest tax rate	decrease
C	decrease the lowest tax rate	increase
D	increase the lowest tax rate	increase

19 The table shows changes in the Consumer Prices Index (CPI) from the base year, 1, and for the next three years.

year	1	2	3	4
CPI	100	101.1	101.8	102.1

Which statement is correct?

A Consumer prices were highest in year 3.

B The rate of inflation was 2.1% in year 4.

C The rate of inflation was highest in year 2.

D The rate of inflation was lowest in year 1.

20 What is likely to happen when a country is experiencing deflation?

A Consumers delay spending.

B Governments raise interest rates.

C The level of imports increases.

D The real value of money falls.

21 Economic growth can be defined as

A a reduction in a country's rate of inflation.

B an increase in a country's exports.

C an increase in a country's population.

D an increase in a country's productive capacity.

https://xtremepape.rs/

22 The table compares the distribution of employment in selected industries in two years.

industry	employment in millions	
	year 1	year 2
agriculture	4	3
mining	2	2
manufacturing	6	6
retailing	4	4
transport	4	5
total	20	20

How did the distribution of employment change between year 1 and year 2?

	primary sector	secondary sector
A	fell	rose
B	fell	unchanged
C	rose	fell
D	rose	unchanged

23 In a year, two changes occurred in a company.

Company directors' salaries increased by 15%.

Office workers' wages increased by 5%.

The rate of inflation was 3.4%.

What happened to real income?

	company directors' real income	office workers' real income
A	fell	fell
B	fell	rose
C	rose	fell
D	rose	rose

https://xtremepape.rs/

24

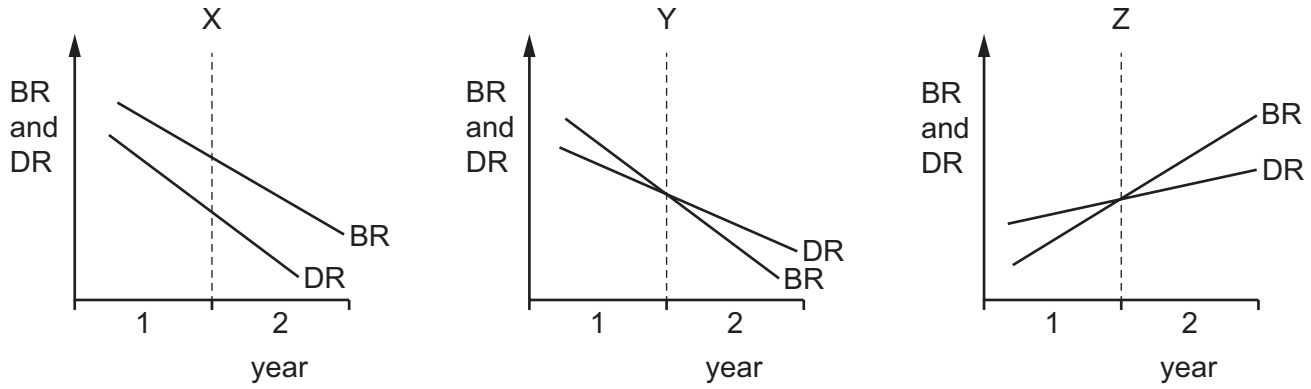

The diagrams show birth rate (BR) and death rate (DR) in three countries, X, Y and Z, in two years, 1 and 2.

There was no migration.

Where was there a rise in population in year 1 and a fall in population in year 2?

A X and Z **B** X only **C** Y and Z **D** Y only

25 The richest 60% of the population of a high-income economy received an increase in income. The income of the rest of the population did not change.

What happened to absolute and relative poverty?

	absolute poverty	relative poverty
A	increased	increased
B	increased	remained constant
C	remained constant	increased
D	remained constant	remained constant

26 Gross Domestic Product (GDP) is a better measure of comparative living standards when it is adjusted for the effects of

A exports and inflation.

B imports and exports.

C population change and exports.

D population change and inflation.

https://xtremepape.rs/

27 What is the **most** likely benefit for a low-income economy if it removes tariffs on imported goods and services?

A more choice for domestic consumers

B more employment in declining industries

C more exports by domestic firms

D more tax revenue from imports

28 Economies have become increasingly linked through globalisation.

What would discourage this?

A creation of a single world market

B direct foreign investment by multinational companies

C expansion of trade in financial services

D protectionist policies by trading groups

29 What may result from a balance of payments trade surplus?

A The exchange rate appreciates and causes export prices to fall.

B The exchange rate appreciates and causes export prices to rise.

C The exchange rate depreciates and causes export prices to fall.

D The exchange rate depreciates and causes export prices to rise.

30 A country has a deficit on its current account of its balance of payments.

What could increase the size of its deficit?

A increased exports of its services

B increased international competitiveness of its goods

C increased numbers of visitors from abroad

D increased spending on its military bases abroad

© UCLES 2021

https://xtremepape.rs/

BLANK PAGE

https://xtremepape.rs/

BLANK PAGE

https://xtremepape.rs/

BLANK PAGE

Permission to reproduce items where third-party owned material protected by copyright is included has been sought and cleared where possible. Every reasonable effort has been made by the publisher (UCLES) to trace copyright holders, but if any items requiring clearance have unwittingly been included, the publisher will be pleased to make amends at the earliest possible opportunity.

To avoid the issue of disclosure of answer-related information to candidates, all copyright acknowledgements are reproduced online in the Cambridge Assessment International Education Copyright Acknowledgements Booklet. This is produced for each series of examinations and is freely available to download at www.cambridgeinternational.org after the live examination series.

Cambridge Assessment International Education is part of the Cambridge Assessment Group. Cambridge Assessment is the brand name of the University of Cambridge Local Examinations Syndicate (UCLES), which itself is a department of the University of Cambridge.

© UCLES 2021

https://xtremepape.rs/